NAME: _____

MATH 8 SAMPLE TEST 3

No scratch paper No graphing calculators.

This test is in two parts. On part one, you may not use a calculator; on part two, a calculator is necessary. When you complete part one, tear it off and place it at the front of your desk, I will collect it. Once you have turned in part one, you may not go back to it.

PART ONE - NO CALCULATORS ALLOWED

(1) Find each of the following: (Note: here, answers to inverse trig. problems should be in radians, not degrees)

(2 points each)

(a) $\cos^{-1}\left(\frac{-\sqrt{2}}{2}\right)$ = _____

(b) $\cos^{-1}(0)$ _____

(c) $\tan^{-1}\left(\frac{\sqrt{3}}{3}\right)$=_____

(d) $\cos(315^\circ)$= _____

(e) $\sin(120^\circ)$=_____

(f) $\sin^{-1}(2)$= _____

(g) cos(0)= _____

(h) $\sin^{-1}(-1)$=_____

(i) $\cot\left(\frac{7\pi}{4}\right)$ =_____

(j) $\sin^{-1}\left(-\frac{1}{2}\right)$= _____

(k) $\sin^{-1}\left(\sin\left(\frac{5\pi}{3}\right)\right)$= _____

(l) $\tan(135^\circ)$=_____

(2) HOW MANY solutions does each of the following equations with the given restrictions on θ have? (Do not need to solve, just tell how many solutions there would be.)

(1 point each)

(a) $\sin\theta = \frac{1}{5};\ 0 \le \theta < 2\pi$ _____

(c) $\tan\theta = -7;\quad 0 \le \theta \le \pi$ _____

(b) $\theta = \sin^{-1}(0.3)$ _____

(d) $\cos\theta = \frac{2}{7}$ _____

(3) Solve the following equations exactly. (all solutions) (3 points each)

(a) $\cos^2\theta - 1 = 0$

(b) $\sin\left(\frac{x}{3}\right) = \frac{\sqrt{2}}{2}$

---

(4) Solve the following equations exactly for $\boxed{}$. _____ (3 points each)

(a) $\tan(2x) = \sqrt{3}$

(b) $4\cos\theta - 2 = 0$

---

(5) Solve the following equations exactly for $0 \le \theta \le 2\pi$. (3 points each)

(a) $\cos\theta = \frac{1}{4}$

(b) $\sin\theta = -0.3$

(c) $\tan\theta = 5$

NAME: _____

MATH 8 Sample Test 3

PART TWO - CALCULATORS ALLOWED (no graphing calc.)

Show your work on this paper. EXACT answers are expected unless otherwise specified.

Fill in the blanks with the most appropriate, simplified answer.

---

(6)

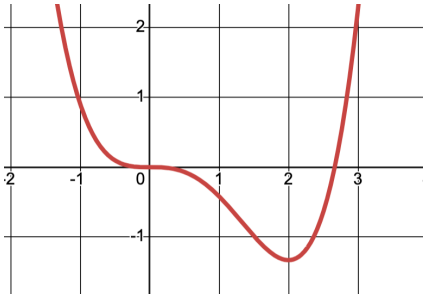

The graph of a function is given. What restriction would you make so that the restricted function has an inverse? (2 points)

---

(7) Given that $\tan(\theta) = -\frac{2}{3}$ and θ is in Quadrant II, find the values of the other 5 trig functions of θ exactly (show work)

(10 points)

$\sin(\theta) =$ _____ $\cos(\theta) =$ _____ $\sec(\theta) =$ _____

$\csc(\theta) =$ _____ $\cot(\theta) =$ _____

---

(8) Evaluate exactly: $\cos\left(\sin^{-1}\left(\frac{1}{5}\right)\right)$ (You must show work, calculator may not be used). (3 points)

(9)

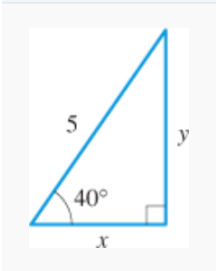

Solve for x and y, exactly (4 points)

---

(10).

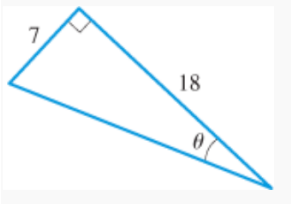

Solve for θ exactly: (2 points)

---

(11)

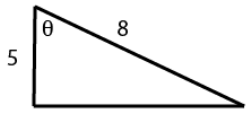

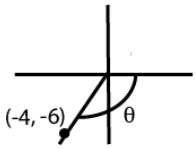

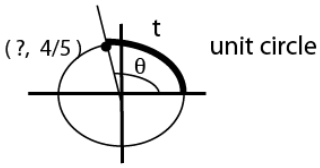

This problem checks your understanding one three versions of the definitions of the trigonometric functions. Given the following figures, find: (2 points each)

(a) tan θ =_____ (c) cos θ =_____ (e) tan t =_____

(b) ☐_____degrees (d) ☐_____degrees (f) ☐_____
(t is a *number, not angle*)

---

(12) An person sitting at the top of a 300 foot cliff at the edge of the ocean observes a ship directly offshore. The angle of depression from the person to the ship is 23 degrees. How far is the ship from shore (exact and approximate) (4 points

(13)

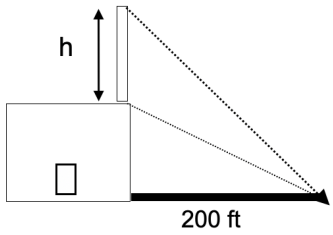

At a point on the ground 200 feet from the base of a building, the angle of elevation to the bottom of a smokestack on the top of the building is 35°, and the angle of elevation to the top of the smokestack is 53°. Find the height, h, of the smokestack exactly. (7 points)

(14)

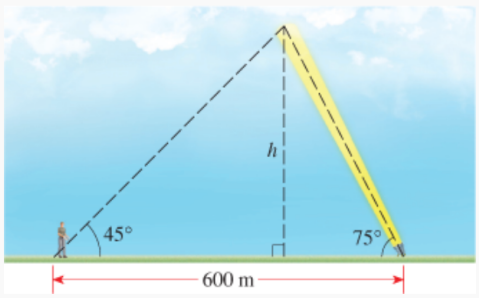

Height of Cloud Cover To measure the height of the cloud cover at an airport, a worker shines a spotlight upward at an angle $75°$ from the horizontal. An observer 600 m away measures the angle of elevation to the spot of light to be $45°$. Find the height h of the cloud cover.

(7 points)